Theory of Music Grade 3

May 2008

TRINITY GUILDHALL

Your full name (as on appointment slip). Please use BLOCK CAPITALS.

_____

Your signature _____

Registration number _____

Centre _____

Instructions to Candidates

1. The time allowed for answering this paper is **two (2) hours**.
2. Fill in your name and the registration number printed on your appointment slip in the appropriate spaces on this paper, and on any other sheets that you use.
3. **Do not open this paper until you are told to do so.**
4. This paper contains **seven (7) sections** and you should answer all of them.
5. Read each question carefully before answering it. Your answers must be written legibly in the spaces provided.
6. You are reminded that you are bound by the regulations for written examinations displayed at the examination centre and listed on page 5 of the current edition of the written examinations syllabus. In particular, you are reminded that you are not allowed to bring books, music or papers into the examination room. Bags must be left at the back of the room under the supervision of the invigilator.
7. If you leave the examination room you will not be allowed to return.

Examiner's use only:

1	
2	
3	
4	
5	
6	
7	
Total	

Section 1 (10 marks)

Boxes for examiner's use only

Put a tick (✓) in the box next to the correct answer.

Example

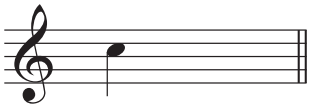

Name this note:

A ☐ D ☐ C ☑

This shows that you think **C** is the correct answer.

1.

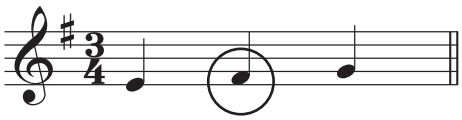

1 Name the circled note:

F ☐ F♯ ☐ A ☐

1.

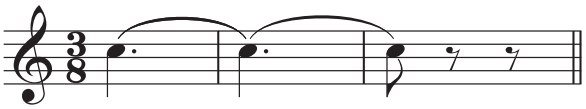

2 Add the total number of quaver beats in these tied notes.

7 ☐ 8 ☐ 6 ☐

1.3 What does 𝅗𝅥 = 48 mean?

48 ♩ beats per minute ☐
48 𝅗𝅥 beats per minute ☐
48 𝅗𝅥 beats per hour ☐

1.

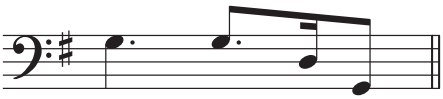

4 Which is the correct time signature?

$\frac{2}{2}$ ☐ $\frac{2}{4}$ ☐ $\frac{6}{8}$ ☐

1.

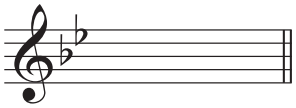

5 Which note is the tonic of the major key shown by this key signature?

G ☐ B♭ ☐ D ☐

1.6 The relative minor of D major is:

A minor ☐ E minor ☐ B minor ☐

Boxes for examiner's use only

Put a tick (✓) in the box next to the correct answer.

1.

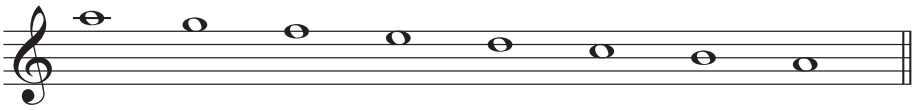

7 Here is the scale of A natural minor. Which degree(s) of the scale will you change to make the scale of A harmonic minor?

None ☐ 6th & 7th degrees ☐ 7th degree ☐

1.

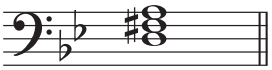

8 Which symbol does **not** fit with this dominant triad?

Dm ☐ D ☐ V ☐

1.

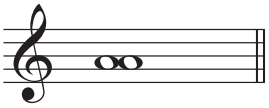

9 Name this interval:

Minor 2nd ☐ Unison ☐ Octave ☐

1.

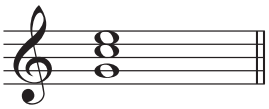

10 Name this triad:

Tonic triad of C major in first inversion ☐
Tonic triad of A minor in second inversion ☐
Tonic triad of C major in second inversion ☐

Boxes for examiner's use only

Section 2 (15 marks)

2.

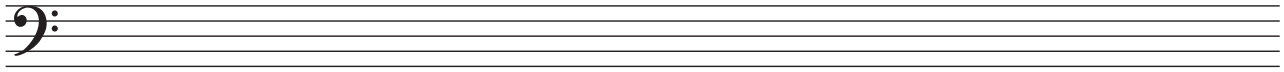

1 Write a one-octave G natural minor scale in minims going up then down. Do not use a key signature, but write in the necessary accidentals.

2.

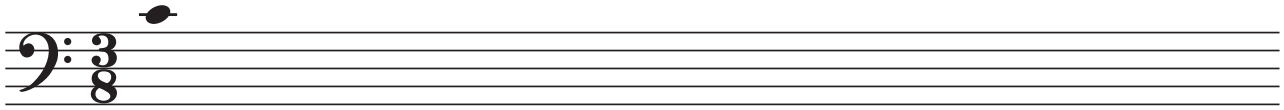

2 Using quavers, write a broken chord using C major tonic triad (going down). Use patterns of three notes each time. Finish on the first **E** below the stave.

Section 3 (10 marks)

3.

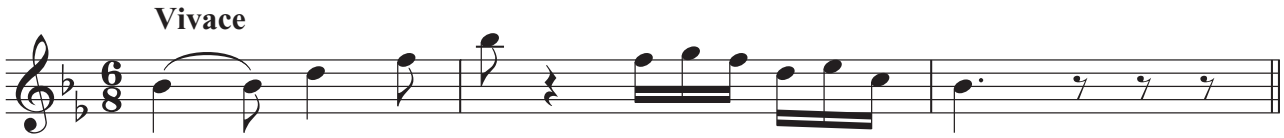

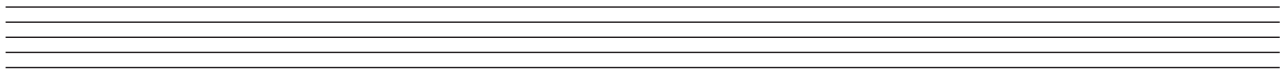

1 The following music contains five different mistakes. Write it out correctly.

Section 4 (15 marks)

4.

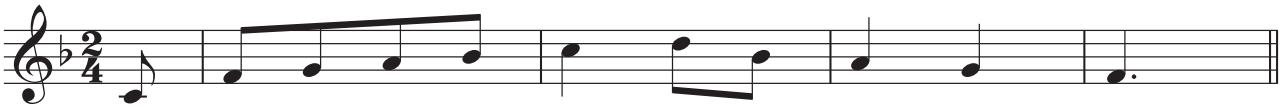

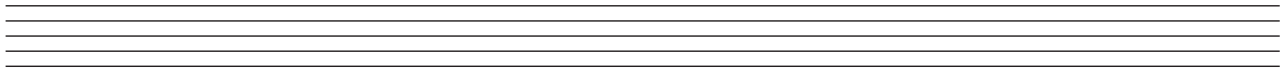

1 Transpose this tune down an octave into the bass clef to make it suitable for a cello or bassoon to play.

Traditional (German)

Boxes for examiner's use only

Section 5 (15 marks)

5.1 Using minims, write out 4-part chords for SATB using the chords shown by the Roman numerals. Double the root in each case and make sure that each chord is in root position.

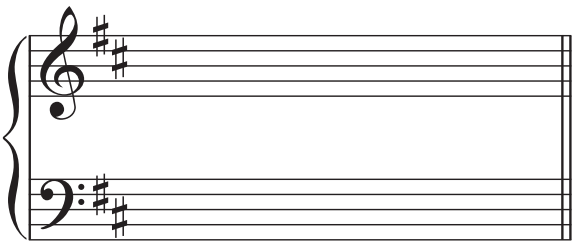

(D major) I

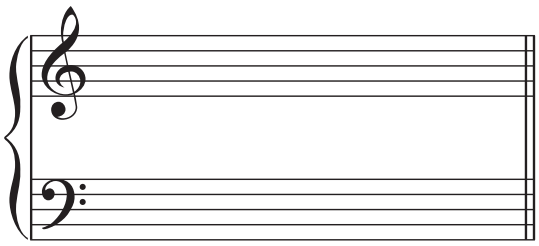

(A minor) i

Section 6 (15 marks)

6.

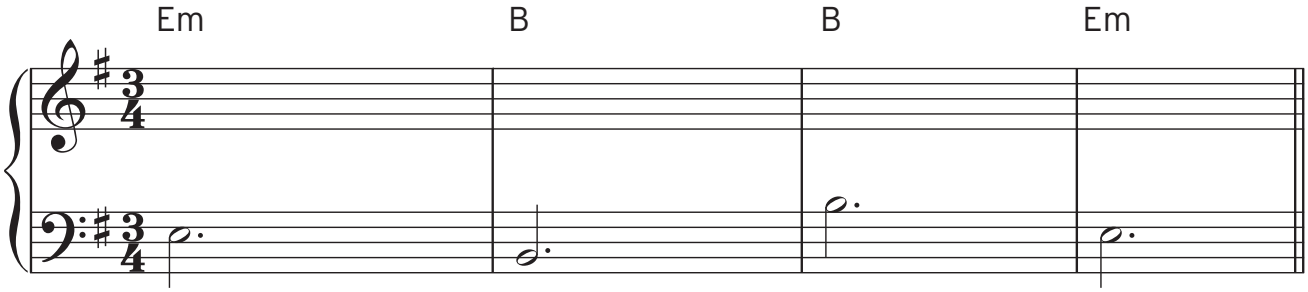

1 Use notes from the tonic or dominant triads shown by the chord symbols to write a tune above the bass line.

Please turn over for Section 7

Section 7 (20 marks)

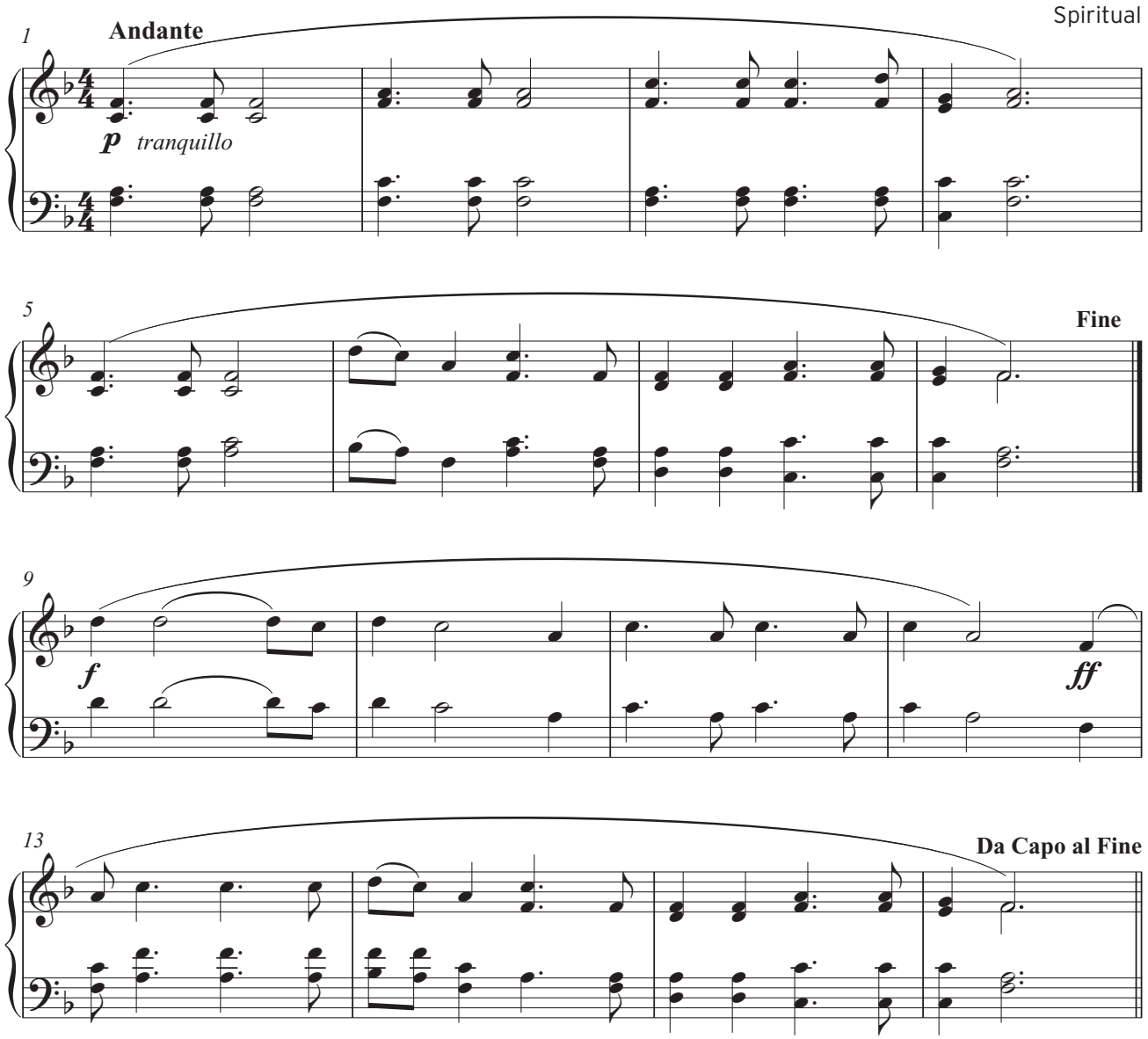

Look at the following piece and answer the questions opposite.

Boxes for examiner's use only

7.1 In which key is this piece? _____

7.2 Name the cadence that finishes this piece._____

7.3 Look at bars 9–12. What do you notice about the pitch (treble and bass parts)? _____

_____

7.4 Write appropriate chord symbols above bars 1 and 2.

7.5 How many phrases are there in the first 8 bars of this piece? _____

7.6 Which phrase in this piece starts on an up-beat? _____

7.7 Circle one bar where you can see a syncopated rhythm.

7.8 What does *tranquillo* mean?_____

7.9 What does **Da capo al Fine** mean?_____

7.10 Describe the dynamic markings in this piece. _____

_____